how many cats?

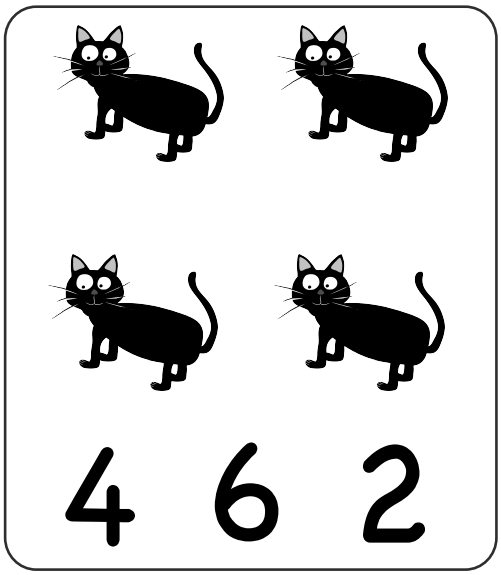

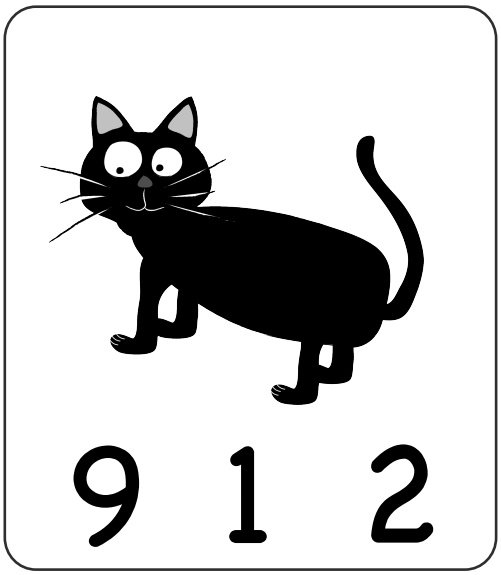

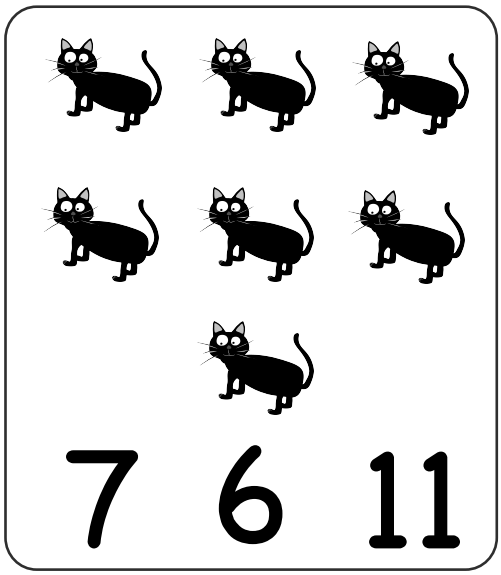

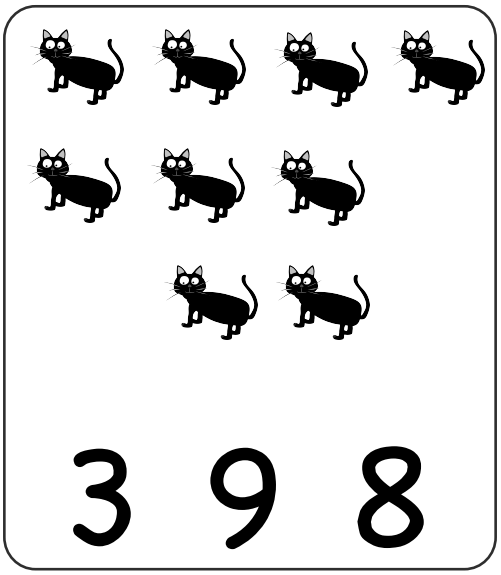

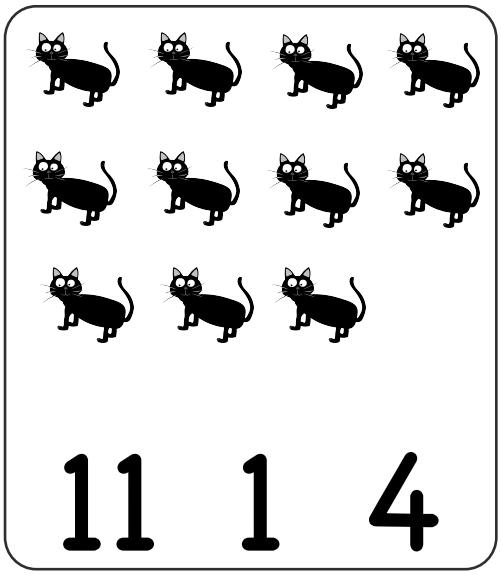

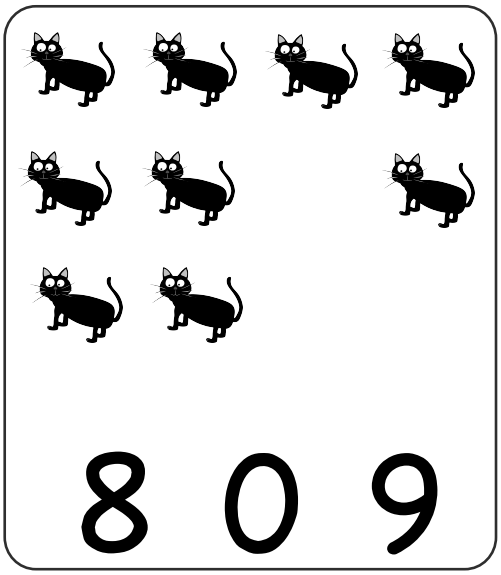

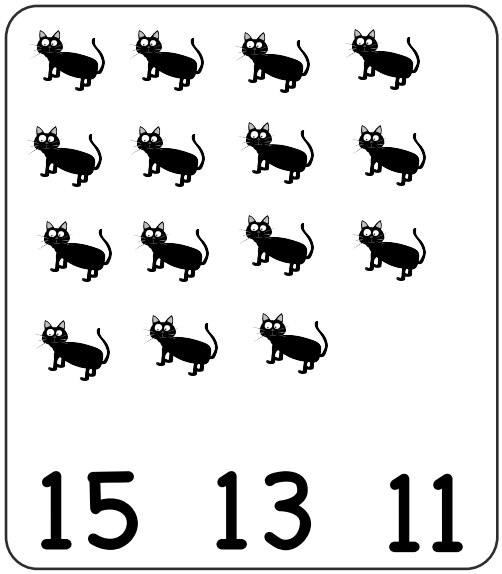

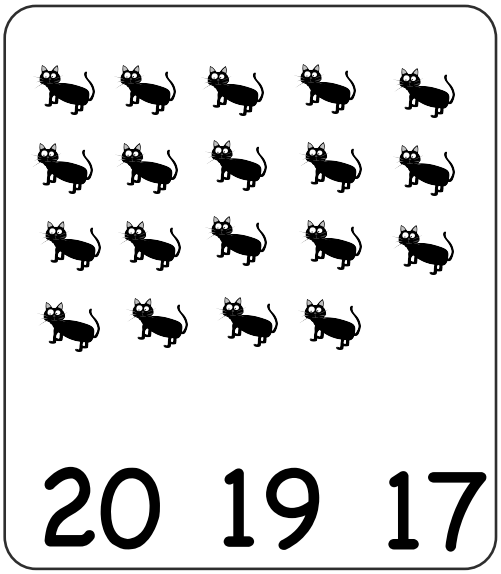

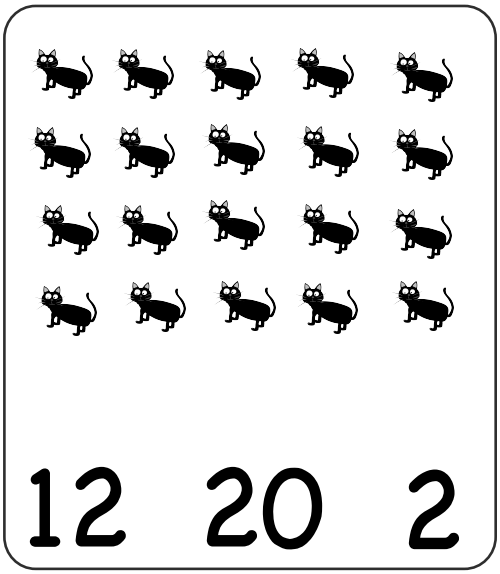

[Count. Circle.]

Copyright 2007. Knock Knock English.
Photocopiable.

knock knock English
Active English for Active Minds